THE VILLAGE INTERNATIONAL SCHOOL "We Nurture Dreams"

Question bank

Grade 1- Maths

Chapter 15 – The Concept of Multiplication

Questions

1.

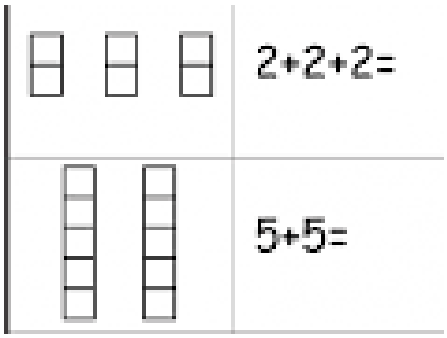

Count and write the answer.

2.

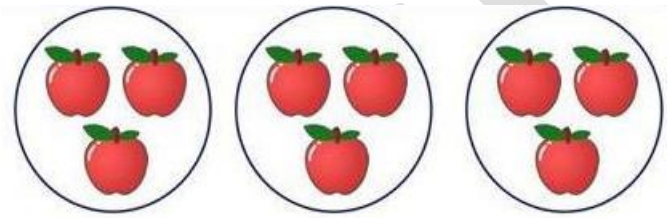

Fill in the blanks.

a) There are ---------- groups.
b) Each group has ---------- apples.
c) There are 3 + 3 + 3 = ---------- apples

3.

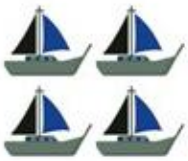

Write the addition and multiplication facts.

4 + 4 = ----------
2 times 4 is = ---------

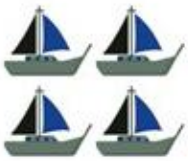

2 groups of 4 each ----------
2 × 4 = ----------

4.

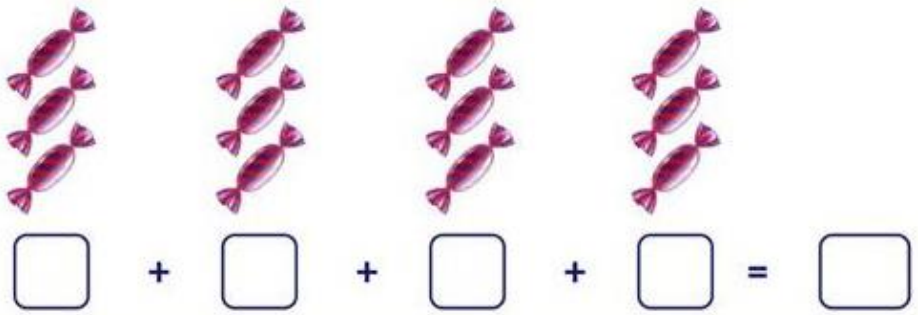

Use the repeated addition to find the sum.

5.

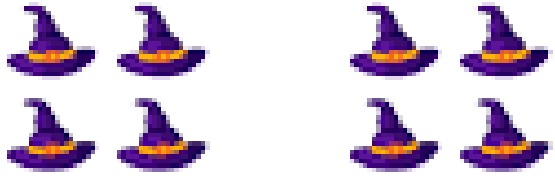

Write a multiplication fact.

---------- × ---------- = ----------

TVIS